February Maths Challenge

Choose a challenge to solve – Can you solve more than one?

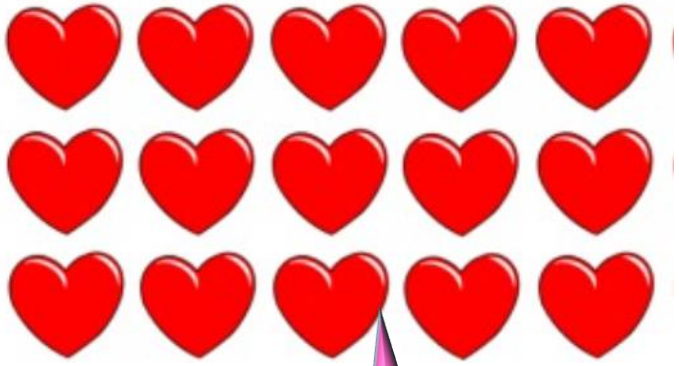

Challenge # 2

Write a multiplication sentence for this array.

Can you solve it using repeated addition and a number line?

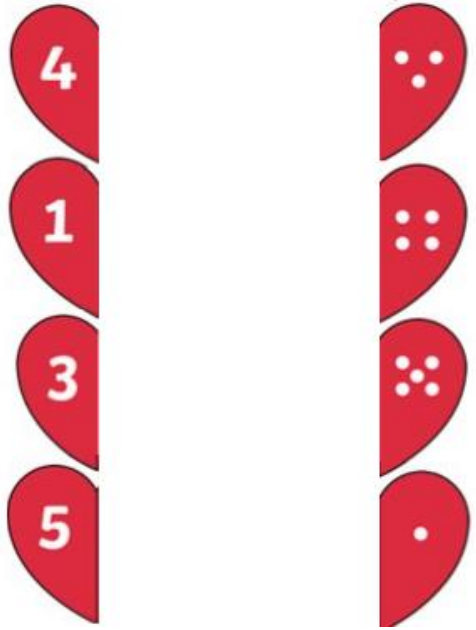

Challenge # 1

Can you match the broken hearts?

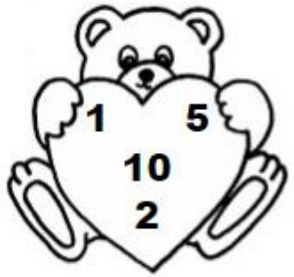

Challenge # 3

Use the following numbers to complete the number sentences:

___ x ___ = 10

___ x ___ = 10

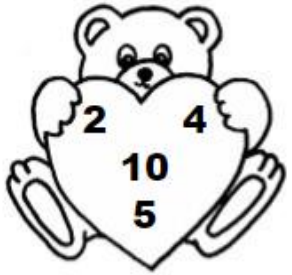

___ x ___ = 20

___ x ___ = 20

Creative Challenge

Can you make a heart using **1 square** and **2 semi-circles** or **2 triangles** and **2 semi-circles**? You can either draw your shapes or be really creative and make your shapes!